Name: Solutions Date: _____

Practice: Circuit Diagrams

Learning Goals

1. I can use proper symbols when drawing circuits.
2. I can draw a circuit diagram that represents a real circuit.

Legend

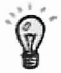
Light bulb

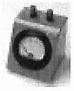
Voltmeter

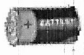
Battery (greater than 4.5V)

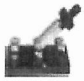
Open switch

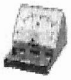
Ammeter

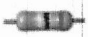
Resistor

Draw each of the following circuits into a proper circuit diagram. *Write in pencil!*

Circuit	Circuit Diagram
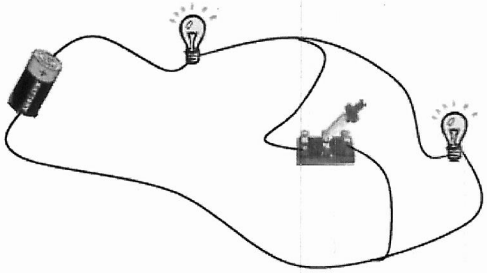	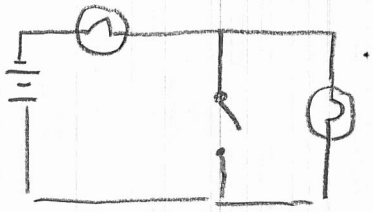
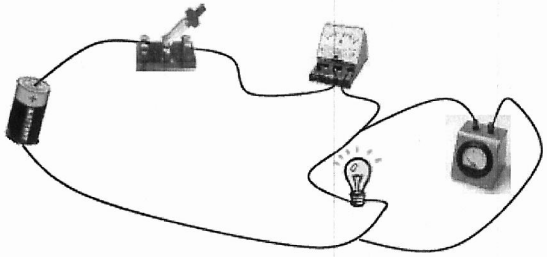	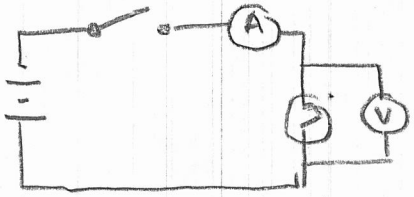
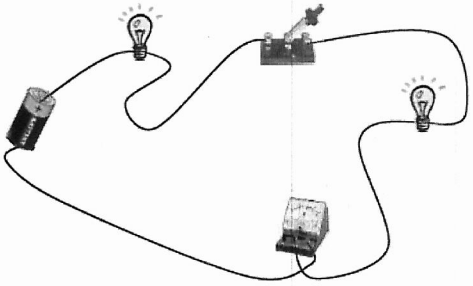	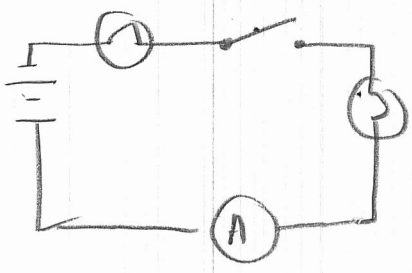

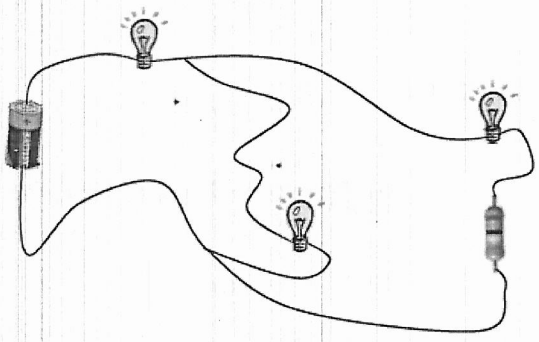

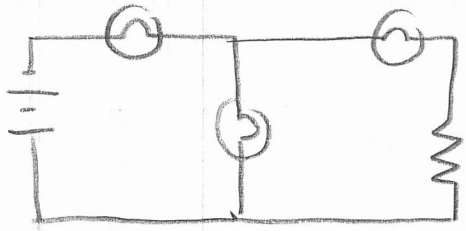

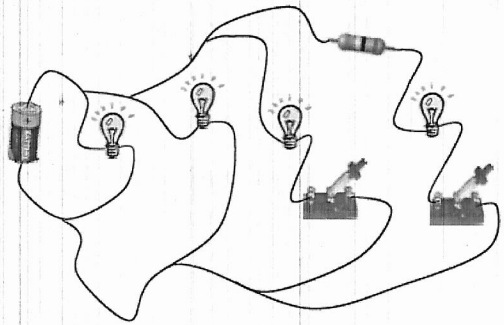

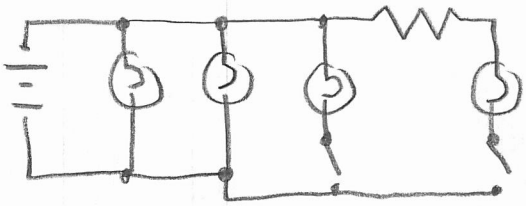

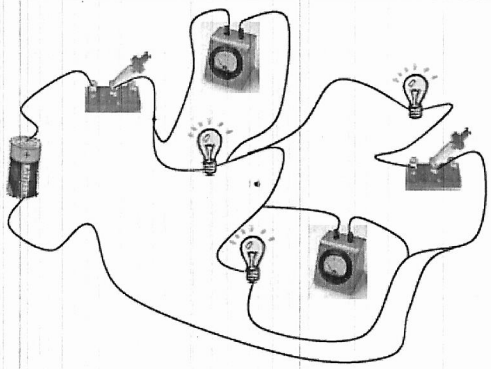

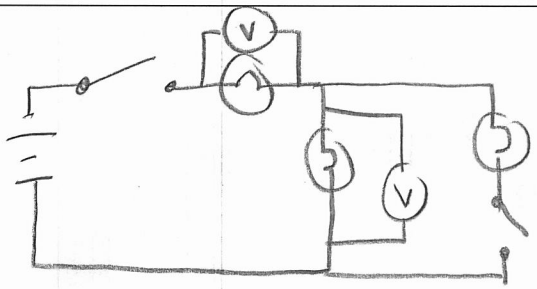

Name: _____ Date: _____