Name: _____ Date: _____

Practice: Circuit Diagrams

Learning Goals

1. I can use proper symbols when drawing circuits.
2. I can draw a circuit diagram that represents a real circuit.

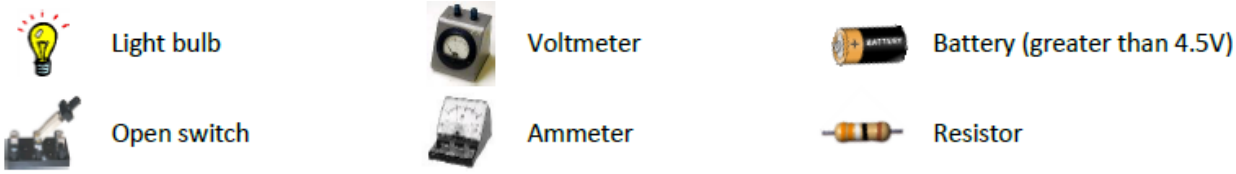

<u>Legend</u>

Draw each of the following circuits into a proper circuit diagram. *Write in pencil!*

Circuit	Circuit Diagram
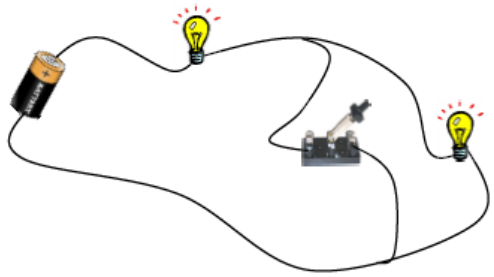	
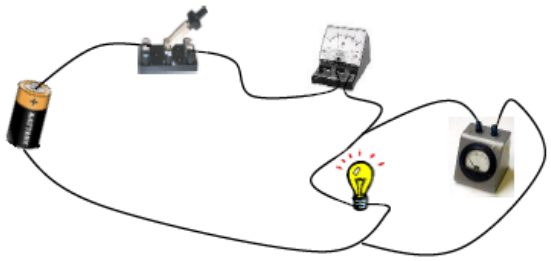	
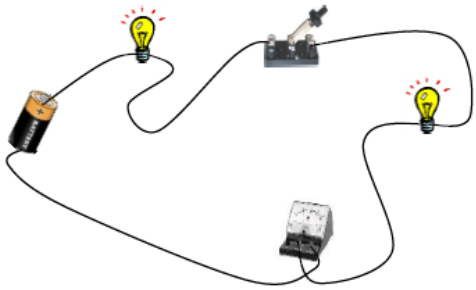	

Name: _____ Date: _____

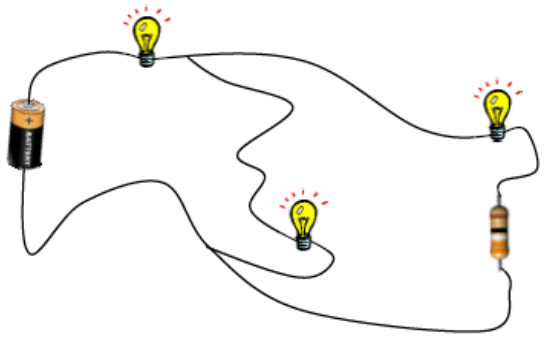	
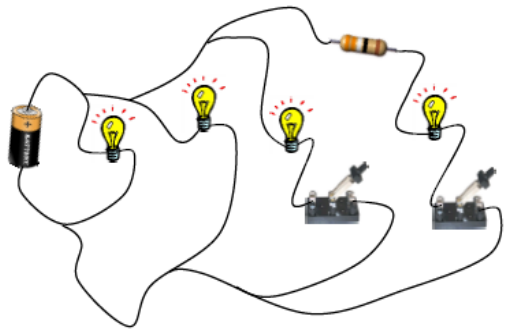	
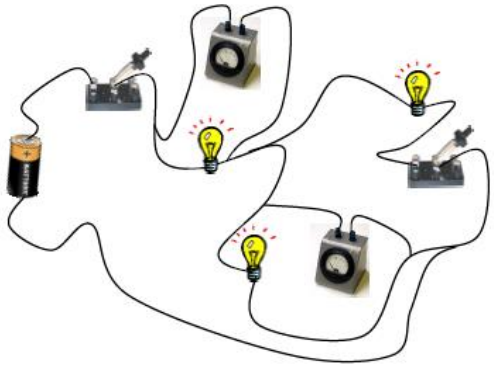	